# MAT 126.01, Prof. Bishop, Thursday, Dec 3, 2020
# Section 7.4 Area and arclength in polar coordinates
# Outline of final

Polar coordinates describe point using $r$ = distance from origin, and $\theta$ = angle from positive real axis.

$$x = r\cos\theta, \quad y = r\sin\theta.$$

**Area formula:** If $r = f(\theta)$,

$$\text{Area} = \frac{1}{2}\int_a^b r^2 d\theta = \frac{1}{2}\int_a^b f(\theta)^2 d\theta.$$

Compute area of one petal of the rose $r = 3\sin(2\theta)$.

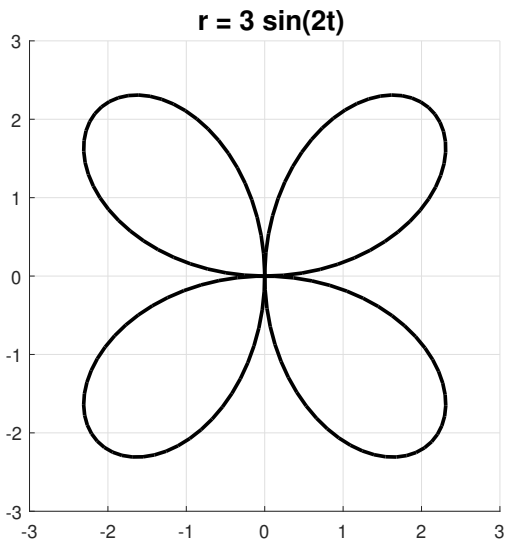

Find area outside circle $r = 2$ and inside $r = 4\cos(\theta)$.

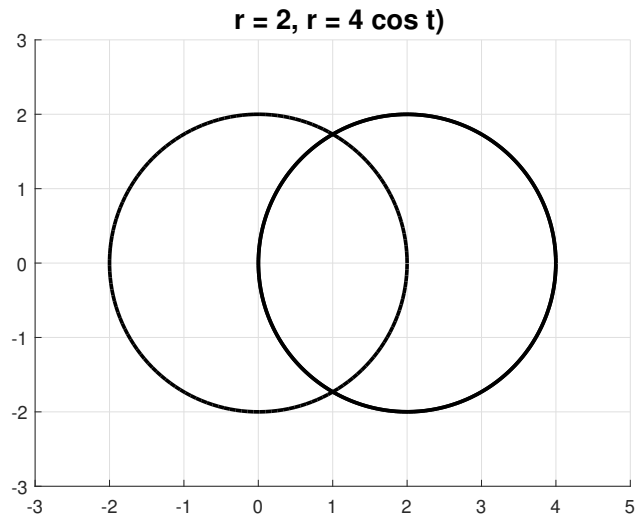

**Arclength formula:** If $r = f(\theta)$,

$$\text{Arclength} = \int_a^b \sqrt{r^2 + (d\theta/dr)^2}\, d\theta = \int_a^b \sqrt{f(\theta)^2 + (f'(\theta))^2}\, d\theta$$

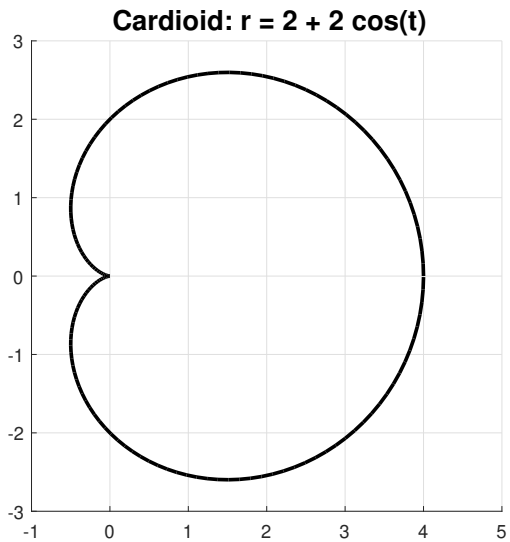

Compute arclength of the cardioid $r = 2 + 2\cos(\theta)$.

**Final exam: 2:15pm to 5:00 pm Thursday Dec 10, 2020**

On Blackboard Lumen page.

Please join Zoom meeting on Zoom page. Turn your camera on.

20 questions, some have multiple parts. 40 point total.

One attempt per answer.

Question 1, 1 part: sigma notation

Question 2, 2 parts: left and right hand sums

Question 3, 1 part: properties of left/right sums

Question 4, 1 part: fundamental theorem of calculus

Question 5, 1 part: acceleration, velocity, position

Question 6, 3 parts: trigonometric substitution

Question 7, 1 part: compute integral from graph

Question 8, 1 part: variable density disk

Question 9, 2 parts: differentiate exponential functions

Question 10, 2 parts: surface area of region of revolution

Question 11, 2 parts: volume of region of revolution

Question 12, 2 parts: arclength of graph

Question 13, 1 part: arclength of graph

Question 14, 1 part: theorem of Pappus

Question 15, 2 parts: disk method

Question 16, 4 parts: partial fractions

Question 17, 2 parts: work problem

Question 18, 4 parts: match formulas for $x(t), y(t)$ to pictures of curves

Question 19, 3 parts: tangents and arclength of parametric curve

Question 20, 5 parts: improper integrals converge/diverge?